Τακτικοί αριθμοί - Τα διπλάσια αθροίσματα

Όνομα:_____

1. Χρωματίζω το:

5ο : 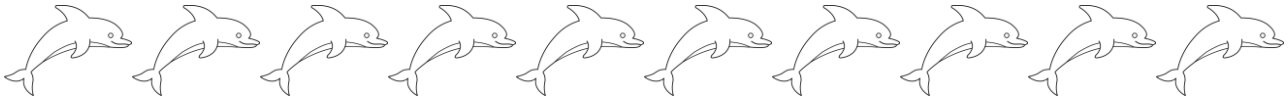

7ο : 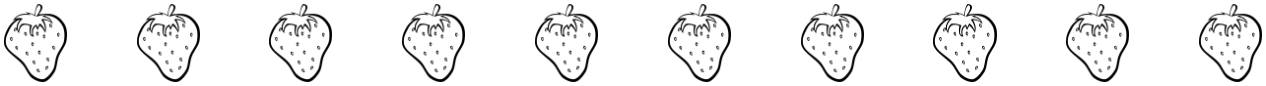

3ο : 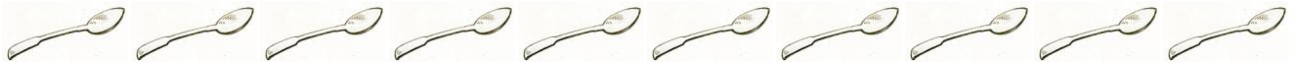

6ο : 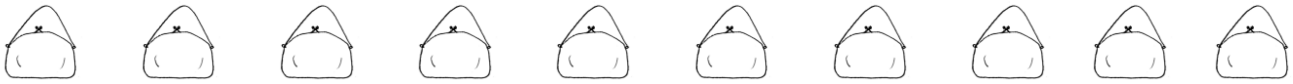

1ο : 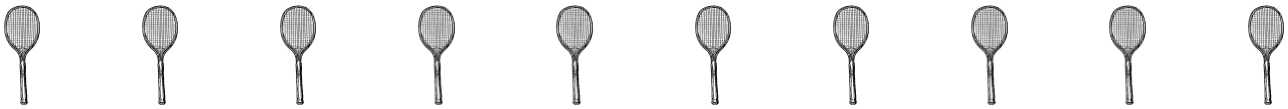

8ο : 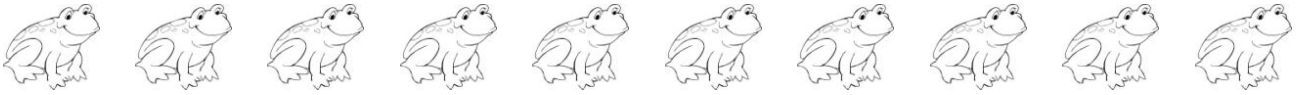

4ο : 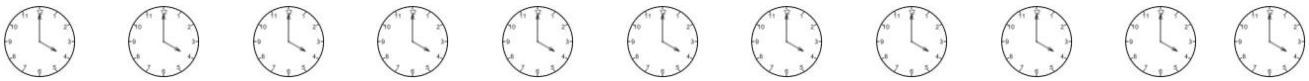

9ο : 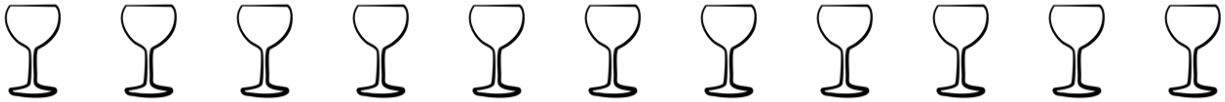

2ο: 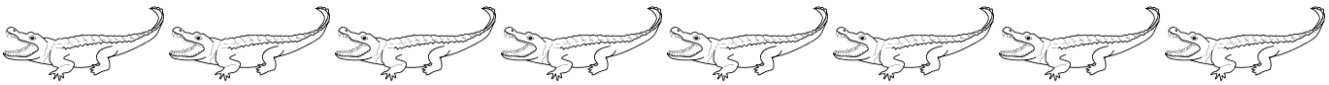

10ο : 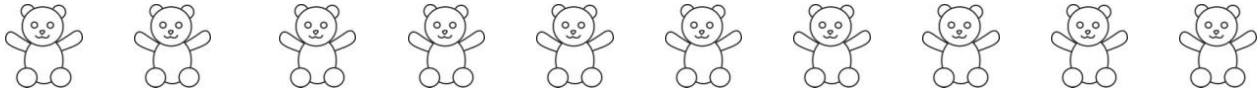

2.

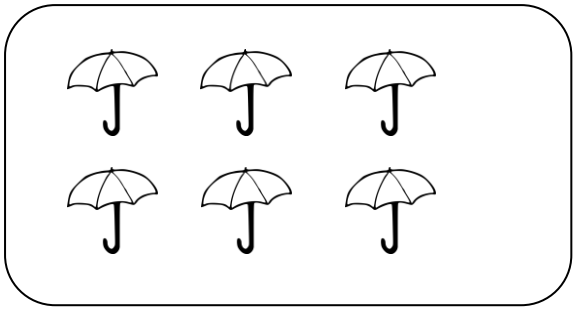

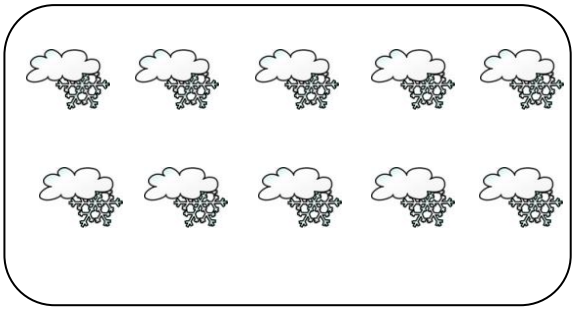

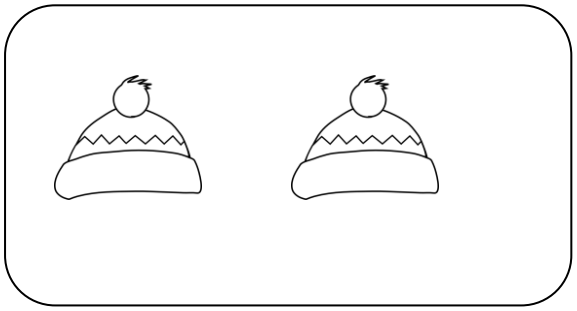

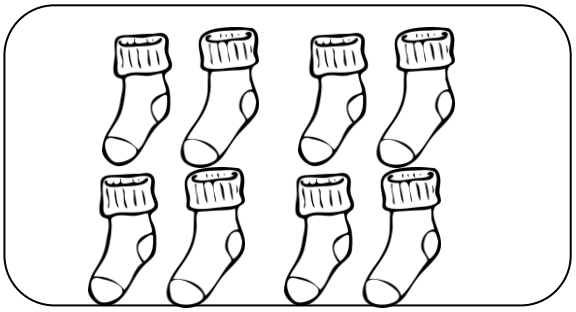

Βάζω σε κύκλο τα μισά

3.

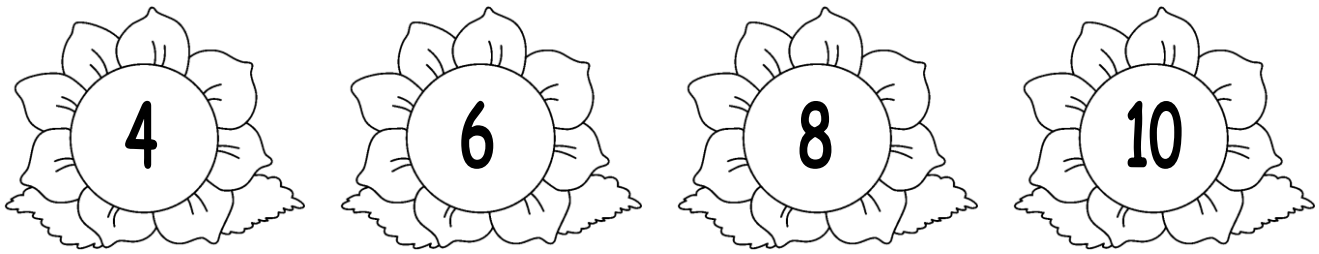

Αντιστοιχίζω τα διπλά αθροίσματα

3+3	5+5	2+2	4+4