Όνομα:_____ Ημερομηνία:_____

1. Γράψε το σωστό κλάσμα

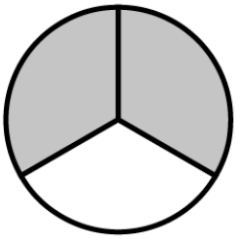 $\frac{2}{3}$	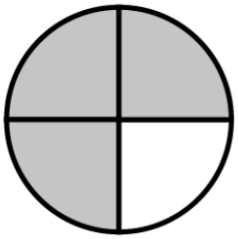 ___
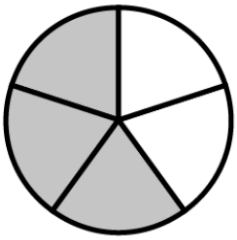 ___	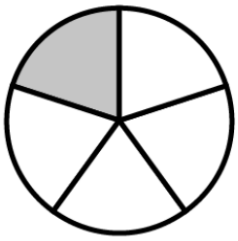 ___
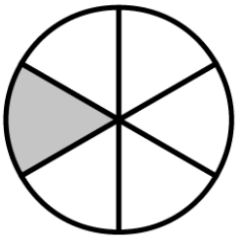 ___	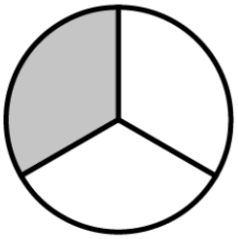 ___
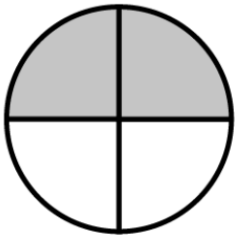 ___	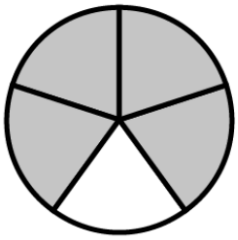 ___
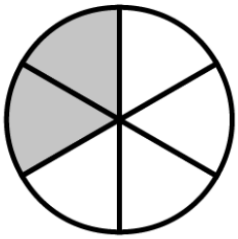 ___	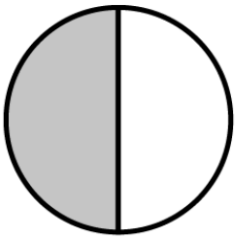 ___