Όνομα:_____ Ημερομηνία:_____

1. Γράψε το σωστό κλάσμα

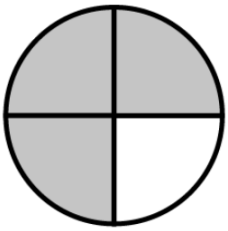 $\frac{3}{4}$	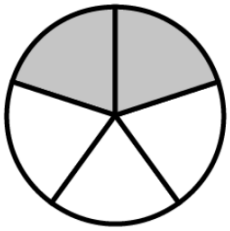 _____
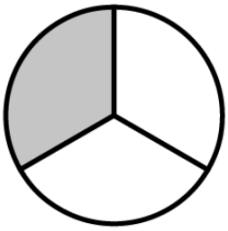 _____	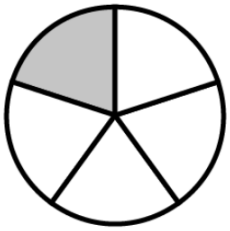 _____
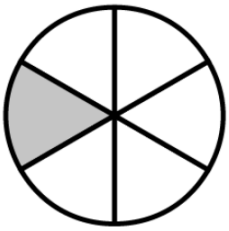 _____	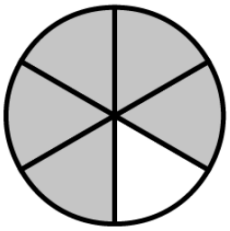 _____
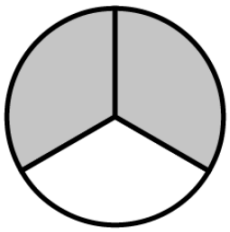 _____	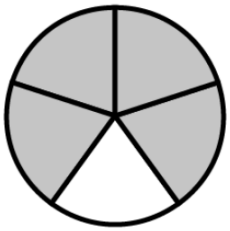 _____
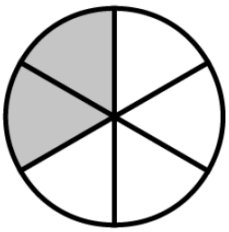 _____	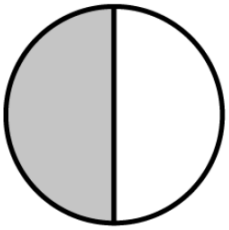 _____