Όνομα:_____ Ημερομηνία:_____

1. Πρόσθεσε τα παρακάτω (ομώνυμα) κλάσματα

1.

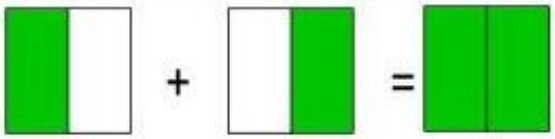

$\frac{1}{2} + \frac{1}{2} = \square$

2.

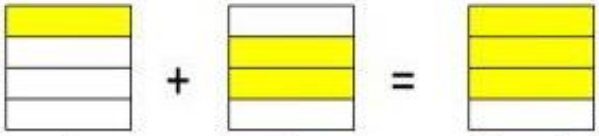

$\frac{1}{4} + \frac{2}{4} = \square$

3.

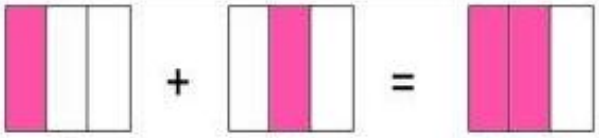

$\frac{1}{3} + \frac{1}{3} = \square$

4.

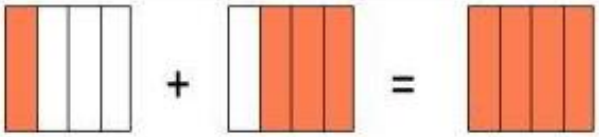

$\frac{1}{4} + \frac{3}{4} = \square$

5.

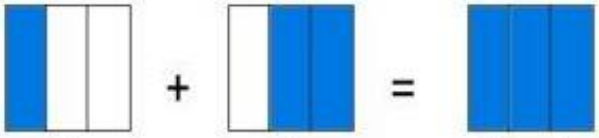

$\frac{1}{3} + \frac{2}{3} = \square$

emathima.gr

Copyright © www.earlychildhoodworksheets.com All right reserved.