Όνομα:_____ Ημερομηνία:_____

1. Γράψε το σωστό κλάσμα

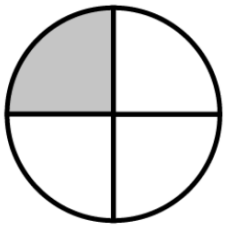 $\frac{1}{4}$	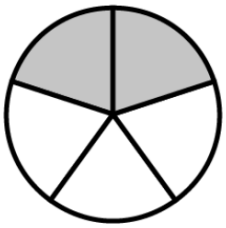 _____
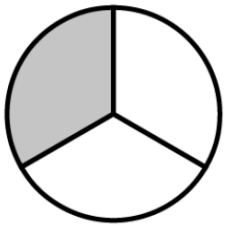 _____	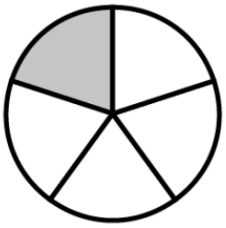 _____
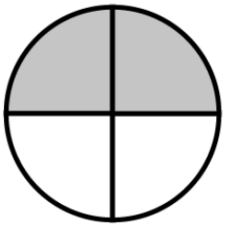 _____	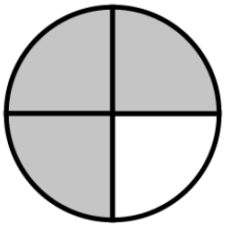 _____
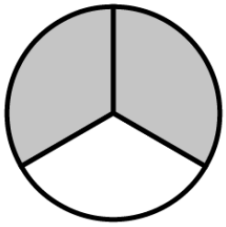 _____	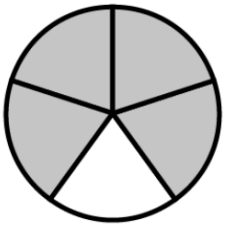 _____
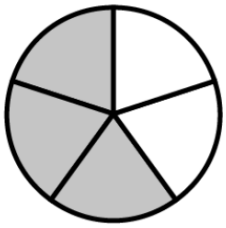 _____	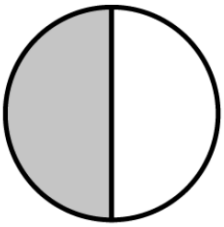 _____

emathima.gr

worksheetfun.com