Όνομα:_____

1. **Γράψε τι ώρα είναι κάτω από κάθε ρολόι ή σχεδίασε την ώρα που σου ζητάει κάθε φορά**

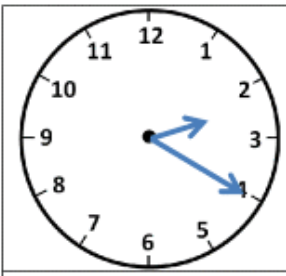	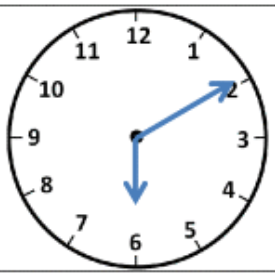	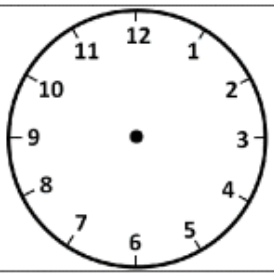	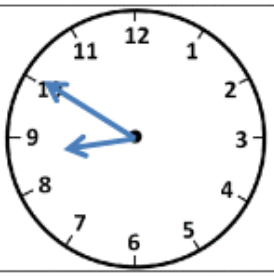
2:20		4:25	
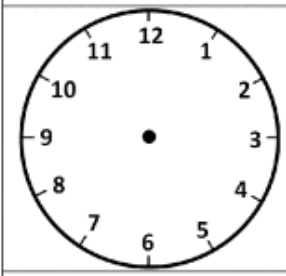	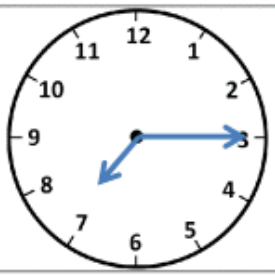	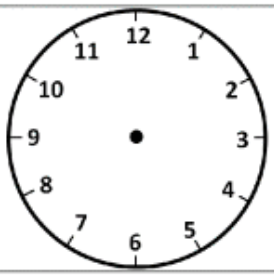	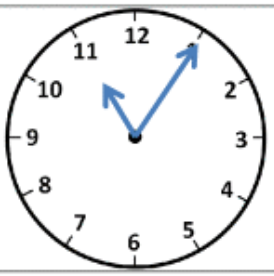
12:30		9:35	
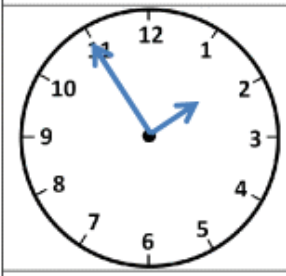	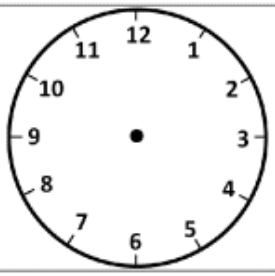	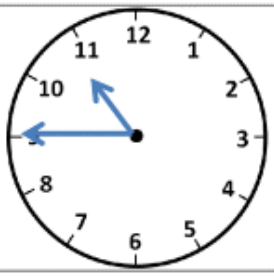	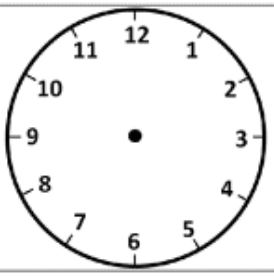
	3:40		5:00
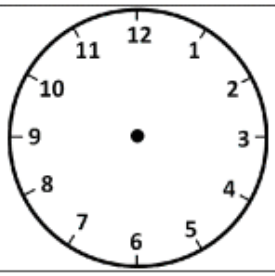	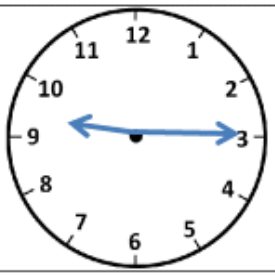	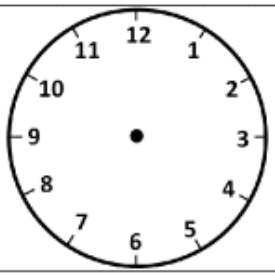	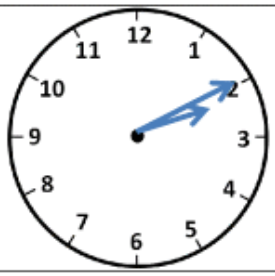
7:35		12:50	