Όνομα:_____

1. Σχημάτισε γεωμετρικά σχήματα

κύκλος			
τετράγωνο			
τρίγωνο			
ορθογώνιο			