## Ο πολλαπλασιασμός του 8 ως «διαδοχική» πρόσθεση

Όνομα :_____

| | | |
|---|---|---|
| 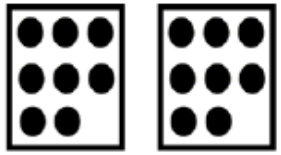 | 8 + 8 = ☐ | 8 × 2 = ☐ |
| 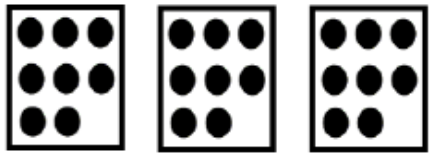 | 8 + 8 + 8 = ☐ | 8 × 3 = ☐ |
| 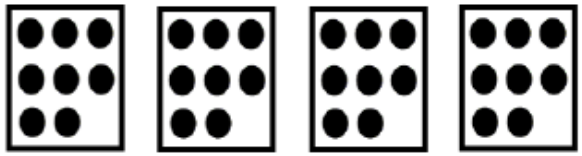 | 8 + 8 + 8 + 8 = ☐ | 8 × 4 = ☐ |
| 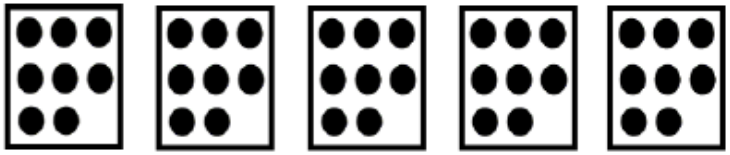 | 8 + 8 + 8 + 8 + 8 = ☐ | 8 × 5 = ☐ |
| 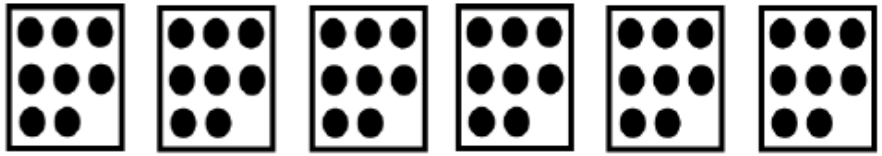 | 8 + 8 + 8 + 8 + 8 + 8 = ☐ | 8 × 6 = ☐ |

*emathima.gr*

Copyright © 2014 -www.worksheetfun.com