Εισαγωγή στα κλάσματα

Όνομα:……

1. **Χρωμάτισε όσο λέει το κλάσμα**

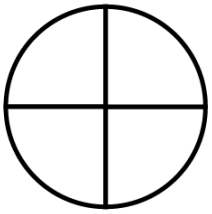 $\frac{1}{4}$	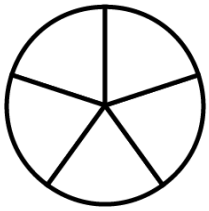 $\frac{2}{5}$
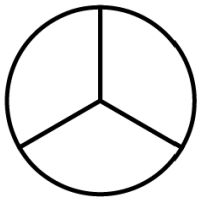 $\frac{1}{3}$	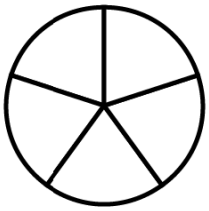 $\frac{1}{5}$
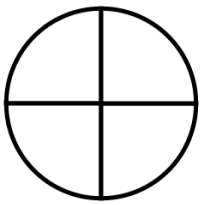 $\frac{2}{4}$	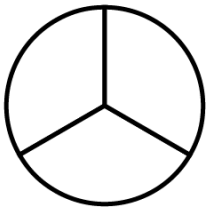 $\frac{2}{3}$
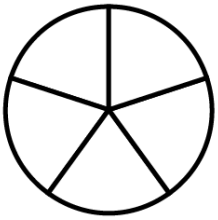 $\frac{3}{5}$	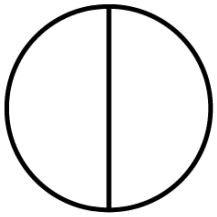 $\frac{1}{2}$
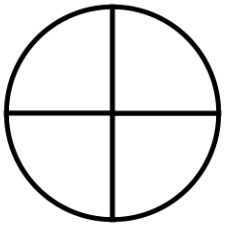 $\frac{3}{4}$	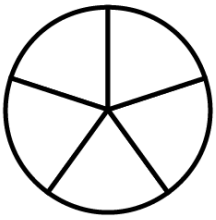 $\frac{4}{5}$

2. Γράψε το κλάσμα δίπλα από κάθε εικόνα

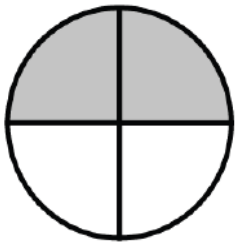

$\frac{2}{4}$

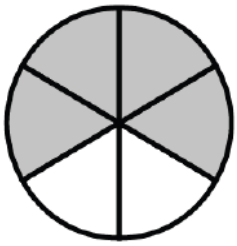

____

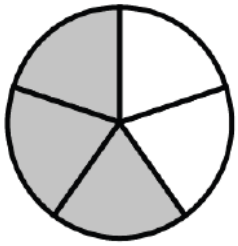

____

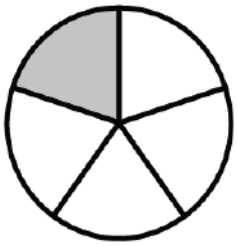

____

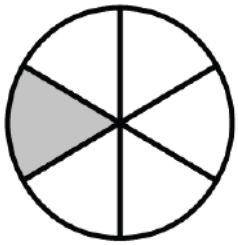

____

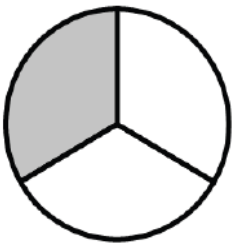

____

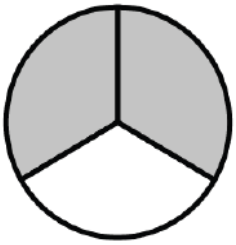

____

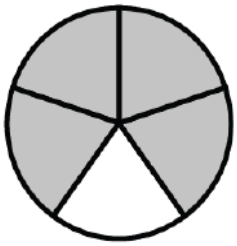

____

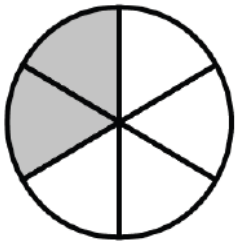

____

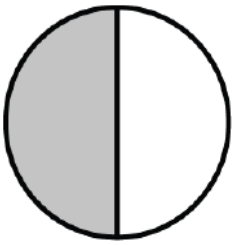

____