Εισαγωγή στα κλάσματα

Όνομα:……

1.

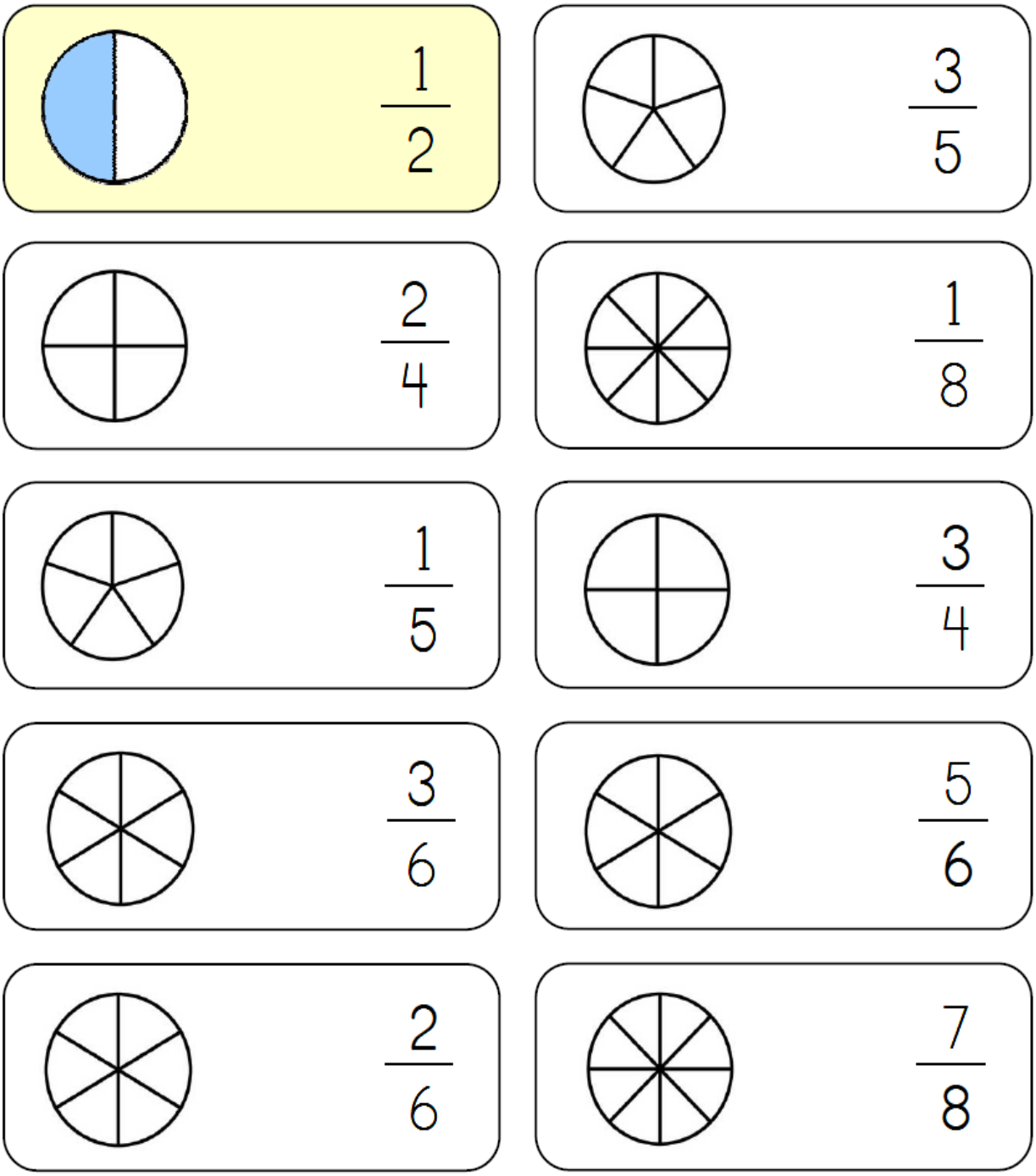

Χρωμάτισε όσο λέει το κλάσμα

2. Κύκλωσε το σωστό κλάσμα, όπως το παράδειγμα

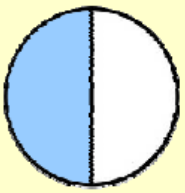

$\frac{1}{2}$ $\frac{1}{3}$ $\frac{1}{4}$

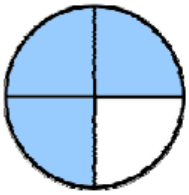

$\frac{2}{3}$ $\frac{3}{5}$ $\frac{3}{4}$

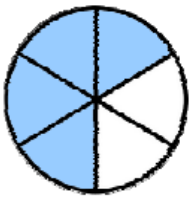

$\frac{4}{5}$ $\frac{4}{6}$ $\frac{3}{6}$

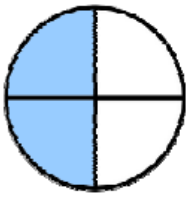

$\frac{2}{4}$ $\frac{3}{4}$ $\frac{2}{5}$

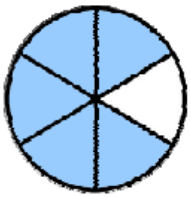

$\frac{4}{6}$ $\frac{5}{6}$ $\frac{5}{8}$

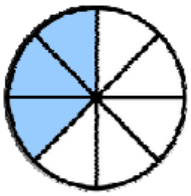

$\frac{2}{8}$ $\frac{3}{8}$ $\frac{3}{6}$

© Copyright KidsLearningStation.com