Εισαγωγή στα κλάσματα

Όνομα:……

1. **Γράψε δίπλα από κάθε εικόνα το σωστό κλάσμα**

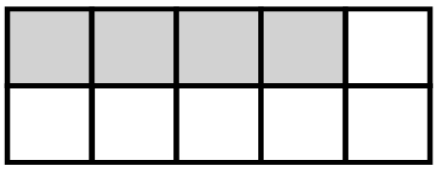	$\frac{4}{10}$
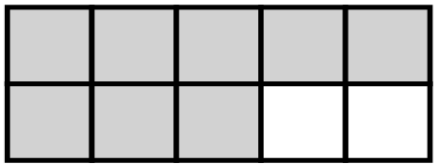	
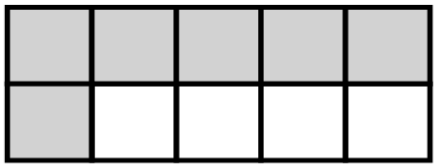	
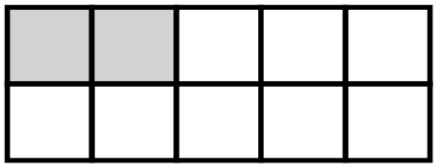	
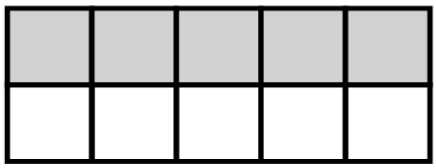	
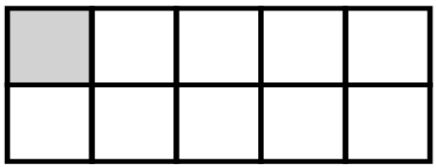	
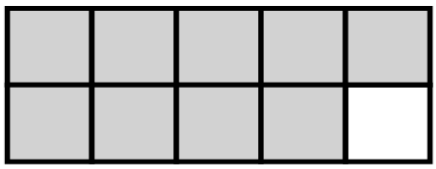	
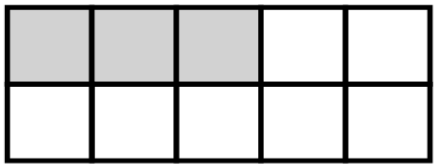	

1.

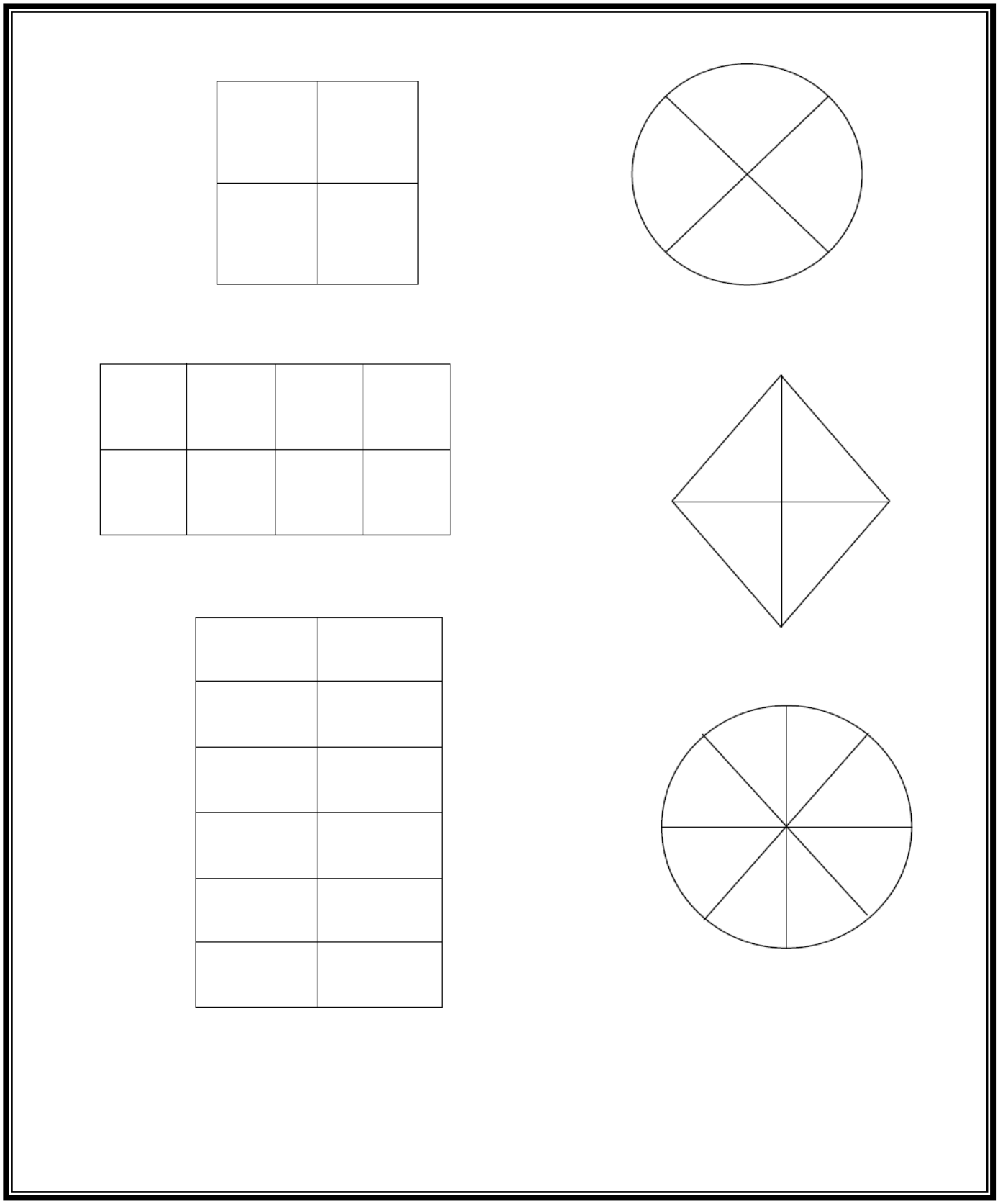

Χρωμάτισε το μισό σχήμα