Οι κλασματικές μονάδες

Όνομα:…….

1. **Χρωμάτισε όσο λέει το κλάσμα**

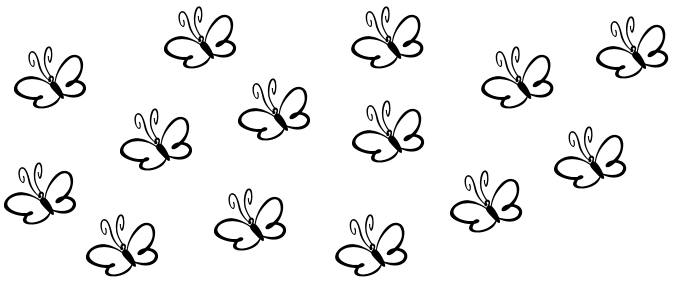

$\frac{1}{2}$

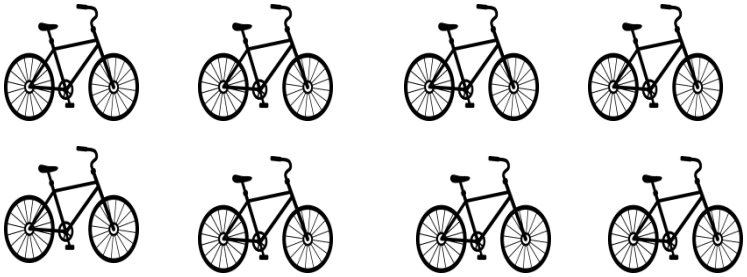

$\frac{1}{4}$

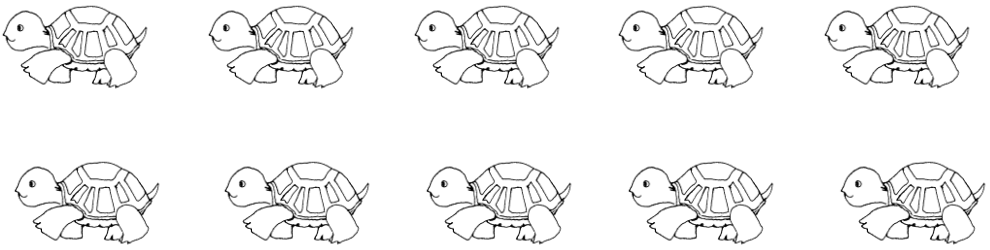

$\frac{1}{5}$