Αθροίσματα μέχρι το 10

Όνομα:_____

1. Πόσο κάνουν;

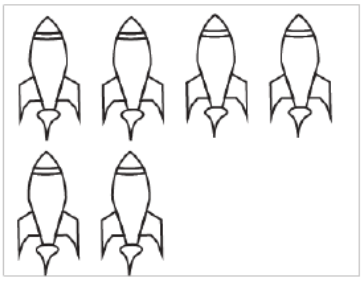
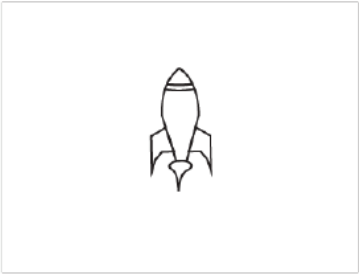

6 + 1 = ☐

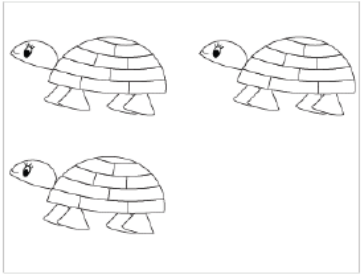
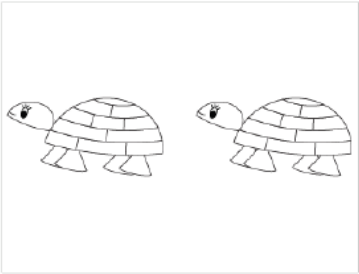

3 + 2 = ☐

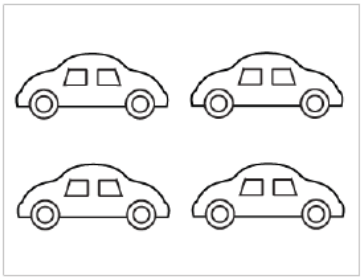
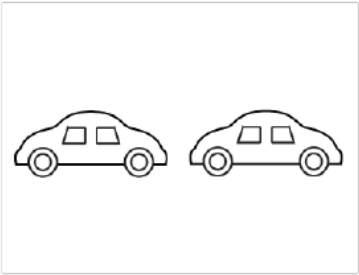

4 + 2 = ☐

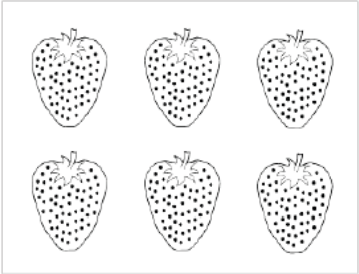
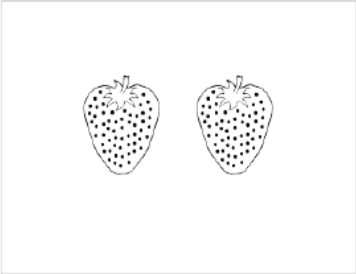

6 + 2 = ☐